Carbonyl Chemistry Worksheet

Some General rules.....
There are a few exceptions (as always), but this sums up a lot of what we will do over the next couple weeks. Please work out the mechanisms. Some of this was covered in lecture on 3/3/00.

I. Aldehydes and Ketones - Addition of a nucleophile under basic conditions

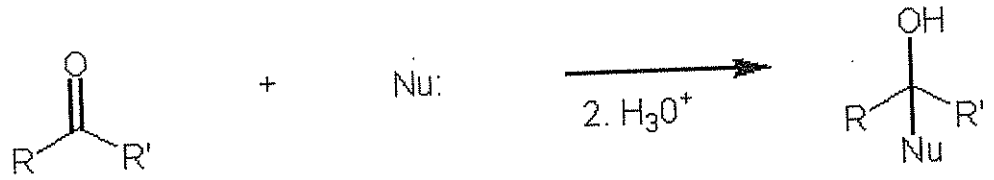

Write the complete mechanism leading to major products for the following reactions.....

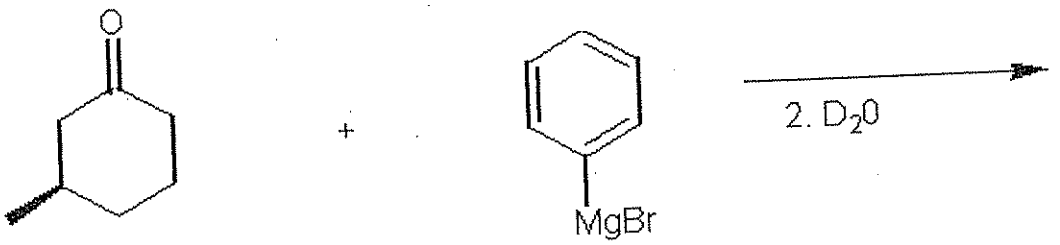

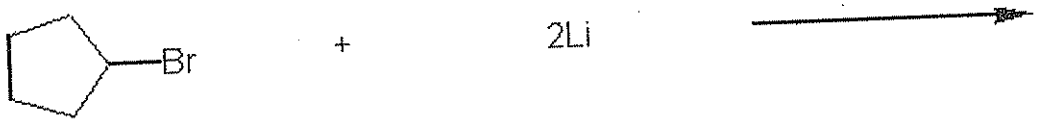

hint: similar to Grignard formation

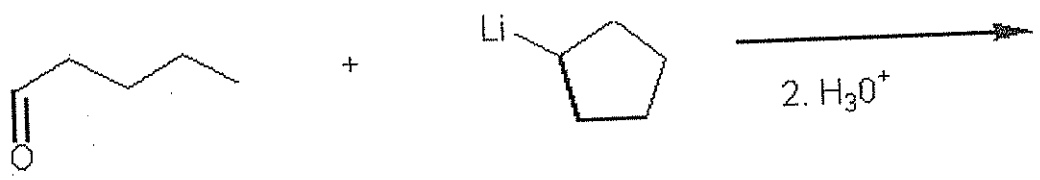

II. Aldehydes and Ketones: Addition of nucleophile under acidic conditions

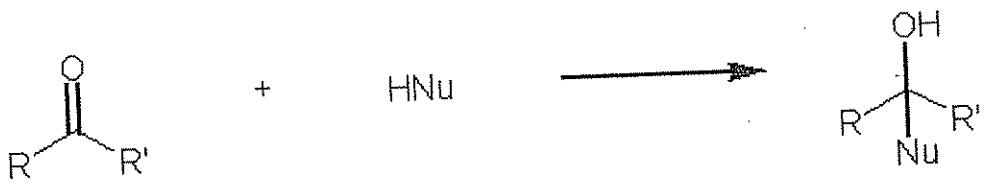

Write a complete mechanism leading to products for the following reactions.

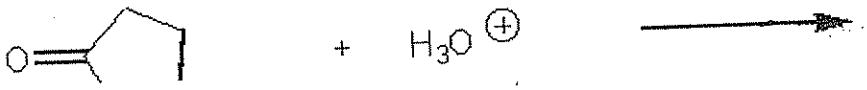

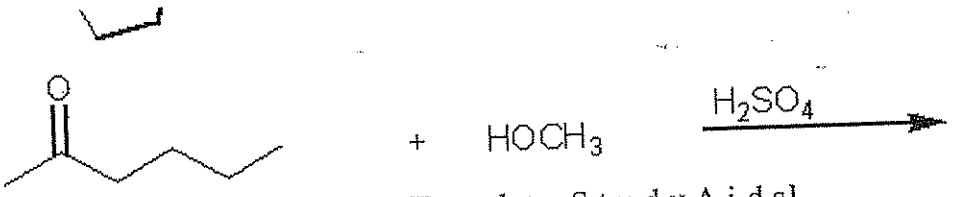

[Back to Study Aids]

Please note that on 3/3/00 I gave an acid type mechanism for the addition of HCN. This is the mechanism that one would write under acid conditions. In your textbook, Loudon writes the mechanism as though the cyanide is adding first. This is because the way the reaction is done best is under basic conditions. The HCN is generated by the addition of sulfuric acid to an excess of a sodium or potassium cyanide. Under these conditions there is free cyanide. This is the approach Loudon is taking.

III.

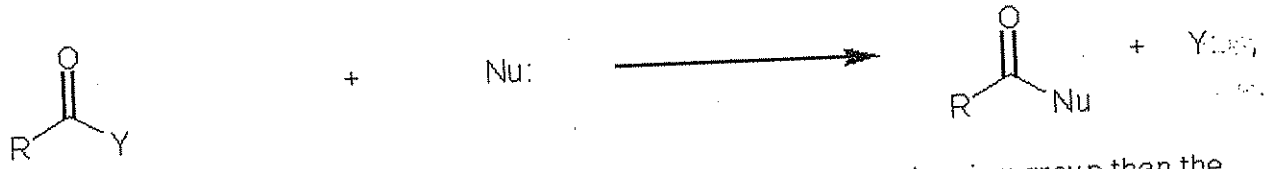

Addition of Nucleophiles to Carboxylic Acid Derivatives Under Basic Conditions

Y = things like X, OCOR or OR, normally a weaker base or better leaving group than the incoming nucleophile

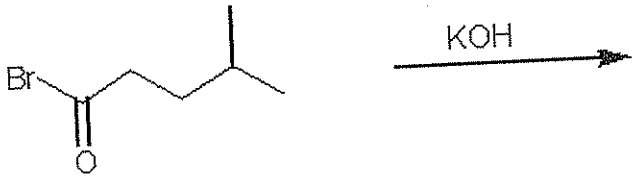

Try to write a mechanism for the following reaction:

Please note that the weakest bond breaks first with the nucleophilic attack.

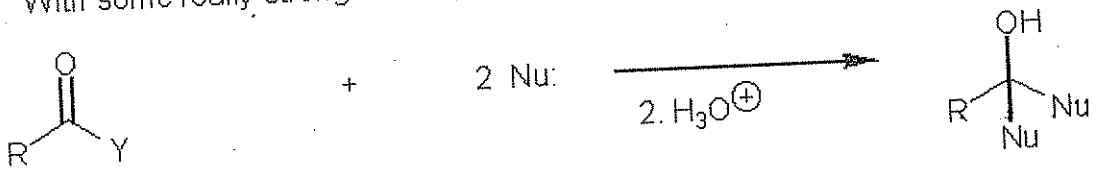

With some really strong nucleophiles, the nucleophile will reaction twice as shown below....

Y = things like X, OCOR or OR, normally a weaker base or better leaving group than the incoming nucleophile

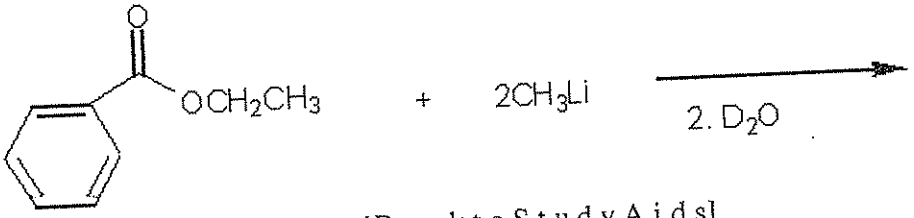

Using the above as a model, write a mechanism for the following organolithium reaction.

[Back to Study Aids]

V.

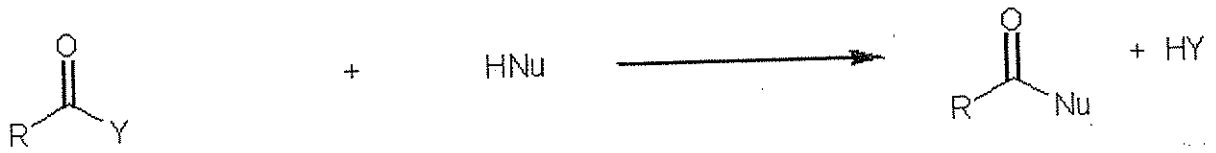

Addition of Nucleophiles to Carboxylic Acid Derivatives Under acidic Conditions

Y = things like X, OCOR, OR, or NR_2

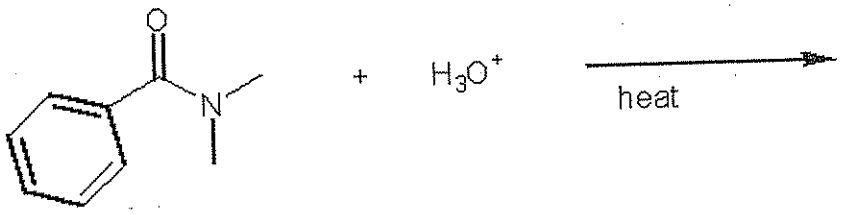

Write the product for the following reaction. Can you write a mechanism? Remember it is under acidic conditions.....

V.

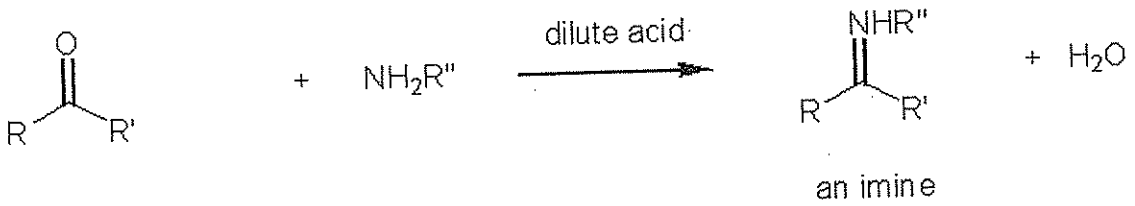

Reaction of Aldehydes and ketones with amines.....

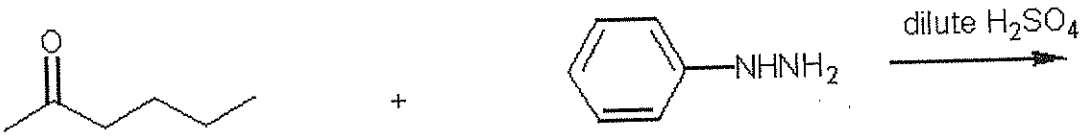

Try to write a logical mechanism for the following reaction. As in all these reactions, the mechanims procedes through a tetrahedral intermediate.

[B a c k t o S t u d y A i d s]

Carboxylic Acid Derivatives - Summary

Name of Derivative In order of Reactivity	Reaction with Water	Reaction with Amine	Reaction with Alcohols	Reaction with LAH	Reaction with Organometallic Reagents
Acyl Halide RCOCl	H_2O, Na_2CO_3				
Acid Anhydride	H_2O				
Ester	H_3O+ or OH-aq				
Amide	H_3O+ or OH-aq				
Nitrile	H_3O+				

Flash Cards Sheet no. 1

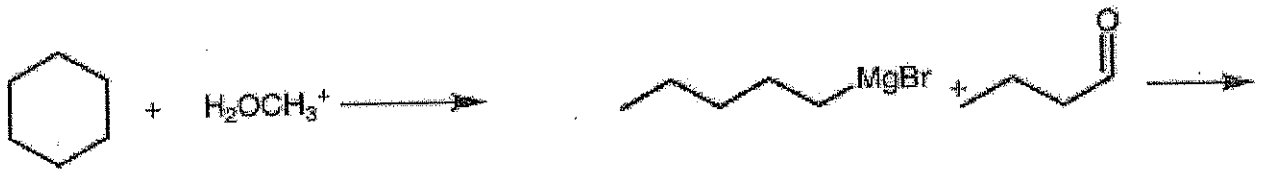

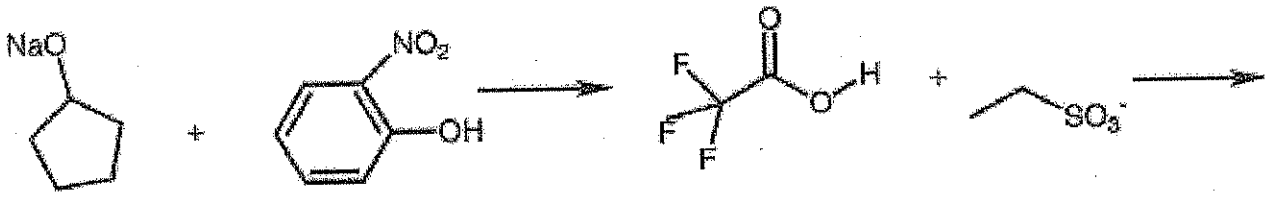

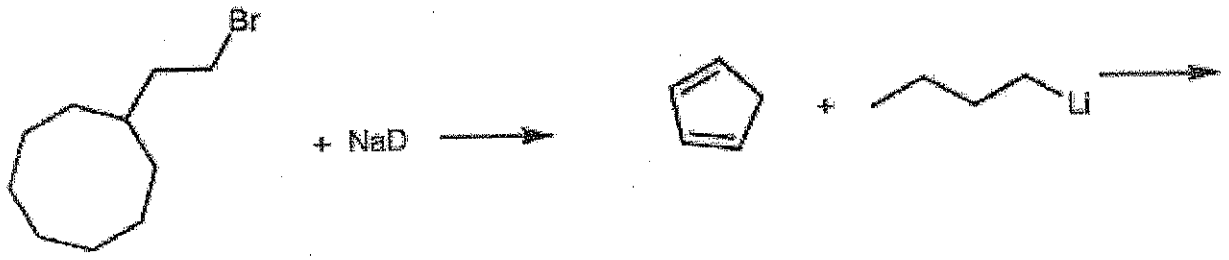

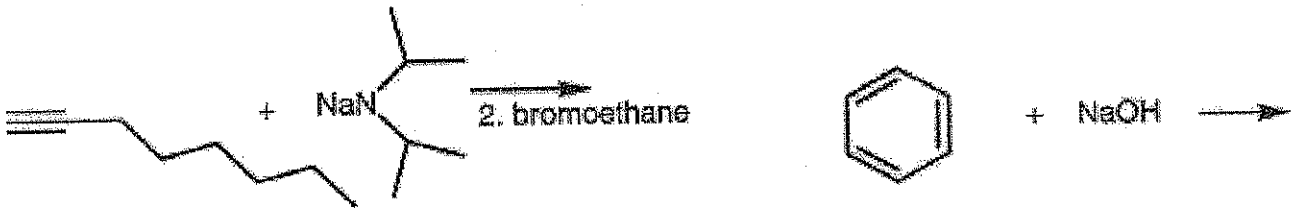

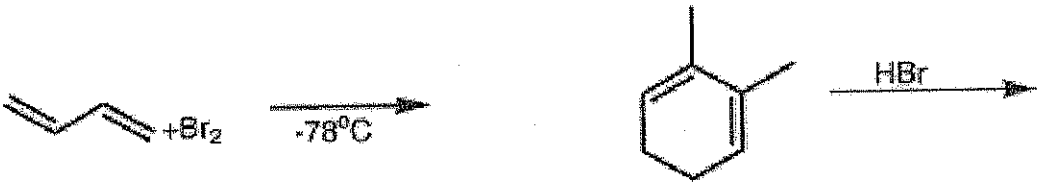

Flash Cards no. 1 - Products Answers are in their relative positions on the cards

No Reaction - There is nothing to protonate in the cycloalkane

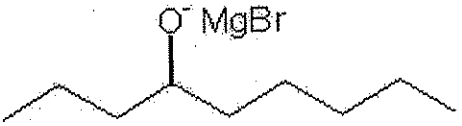

Attacking most positive site in molecule

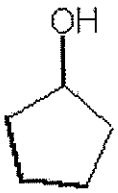

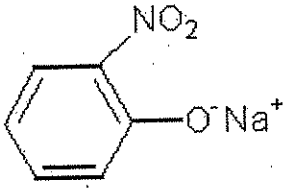

No Reaction - weaker acid and base going to stronger acid and base - see chart

The second structure has resonance stabilization - can you draw structures?

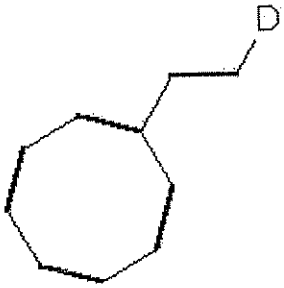

NaBr

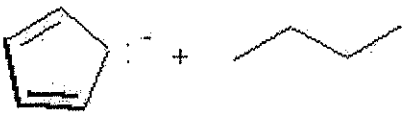

The first structure has resonance stabilization - can you draw structures?

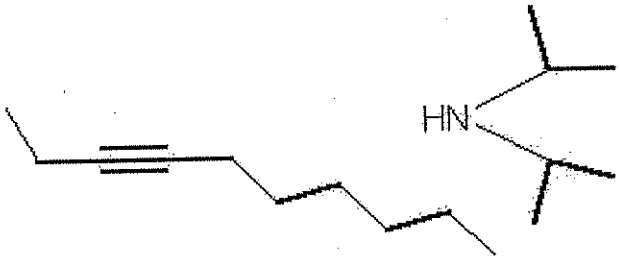

Attacking most positive site in molecule - SN2 type reaction

No Reaction - weaker acid and base leading to stronger acid and base

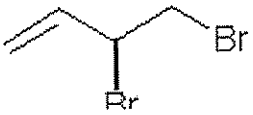

proton abstraction from the terminal alkyne followed by SN2 reaction on bromoethane

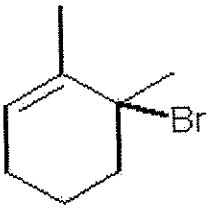

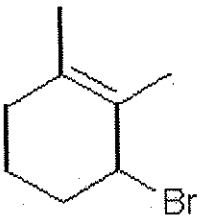

Major, kinetic conditions

No conditions specified - so both products shown

[B a c k t o S t u d y A i d s]

Reaction Sheet 2 - Products

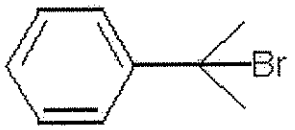

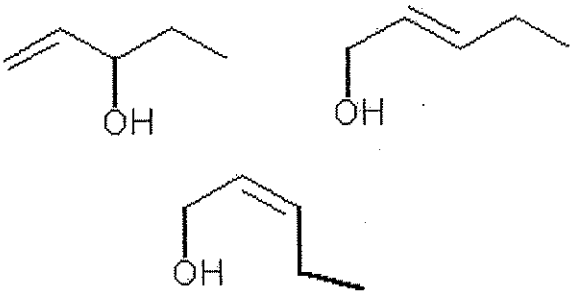

Please note that there is no substitution on the ring in spite of the fact that there is some radical character on ring..... why?

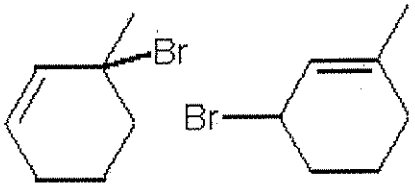

Most likely major

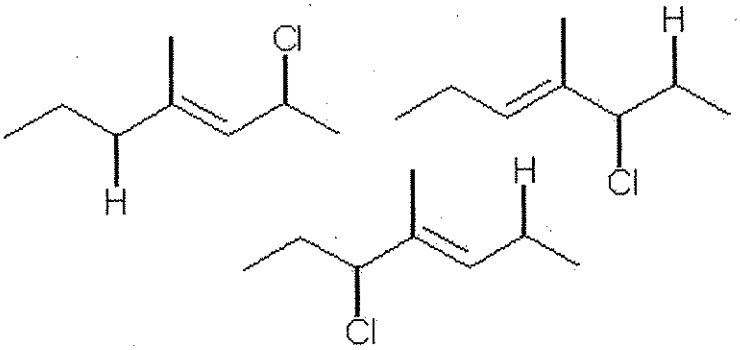

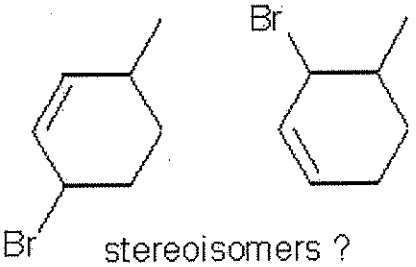

Which stereoisomers are possible here ?

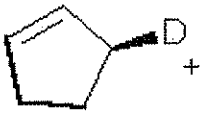

stereoisomers ?

+ enantiomer

No reaction possible due to high stabilization of benzene ring - they do not undergo addition rxns

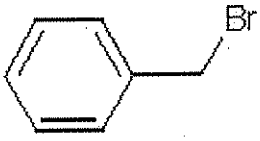

simple, but fast SN2

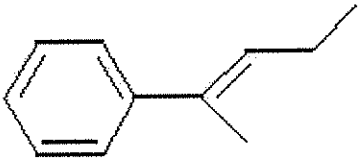

+ geometric isomer

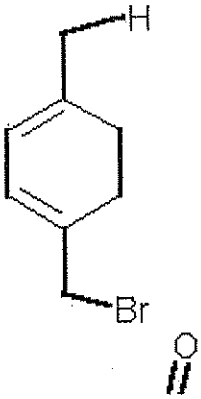

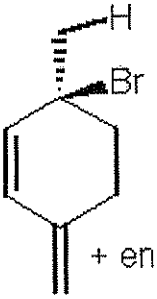

+ enantiomer

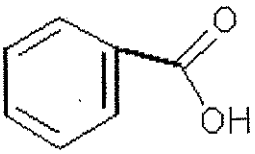

we have not done this one yet

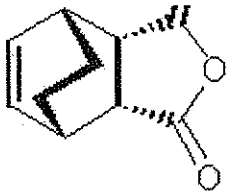

endo normally favored

no reactcion

[B a c k t o S t u d y A i d s]

Chem 212 - Reactions no. 2 Chapter 15/ 17

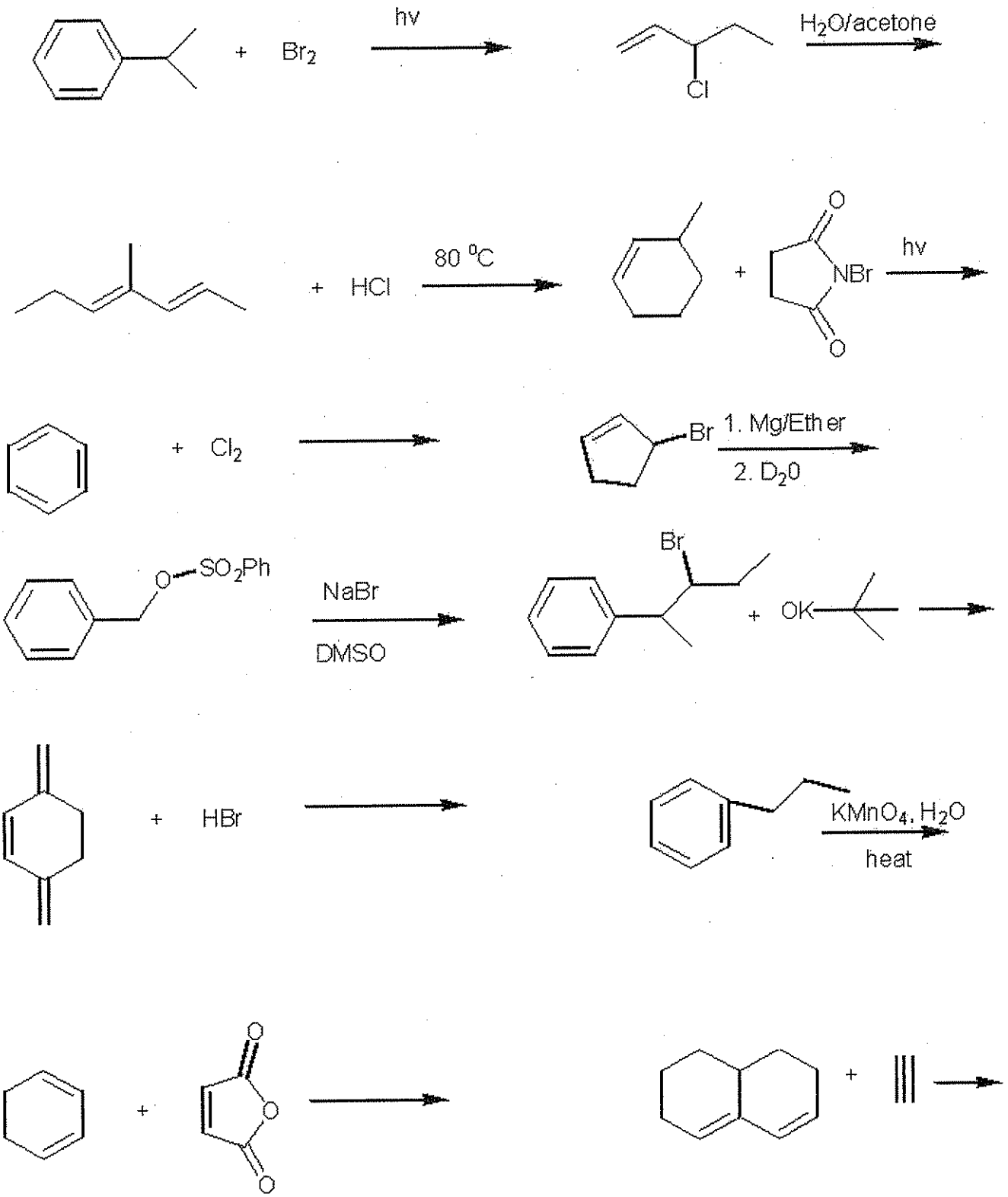

[B a c k t o S t u d y A i d s]

Reaction Sheet no. 3

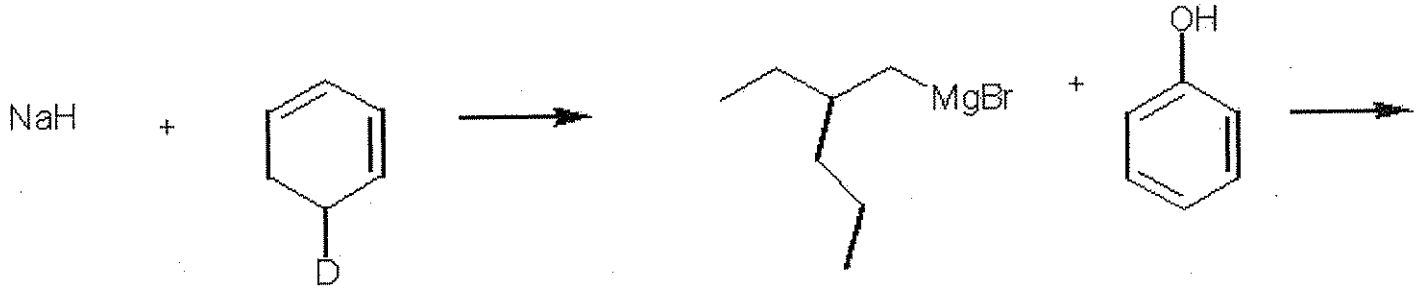

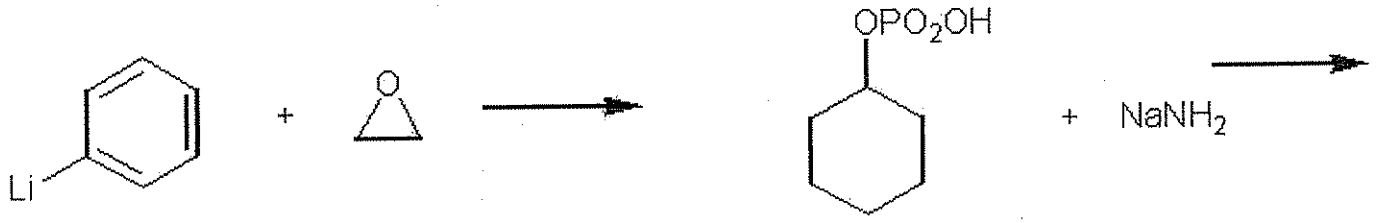

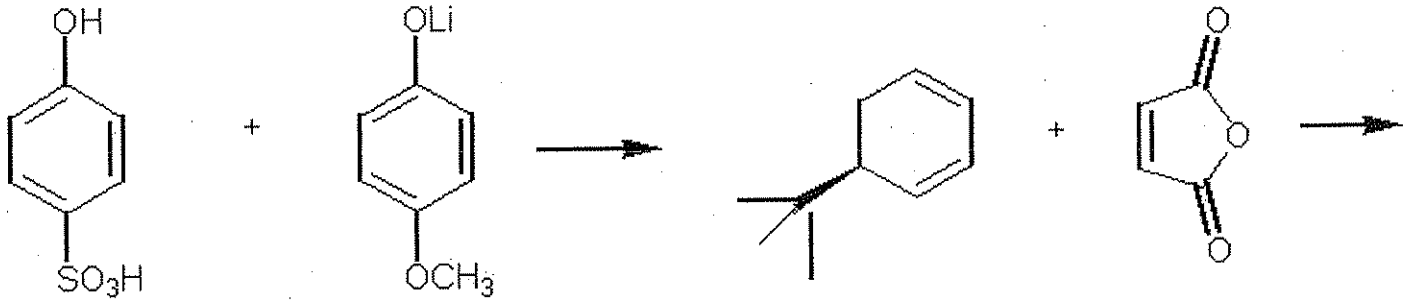

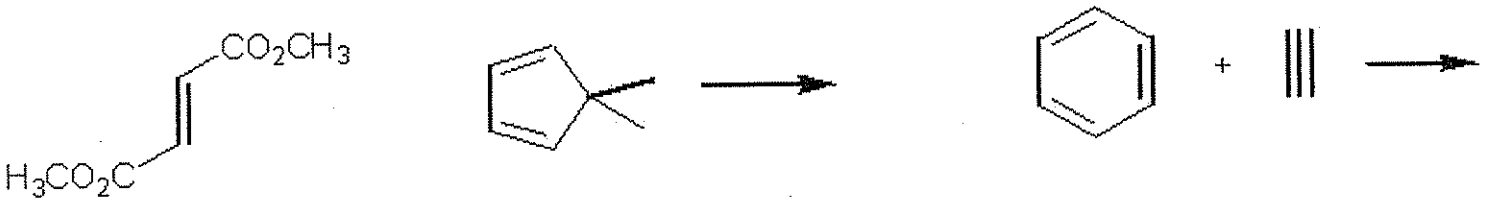

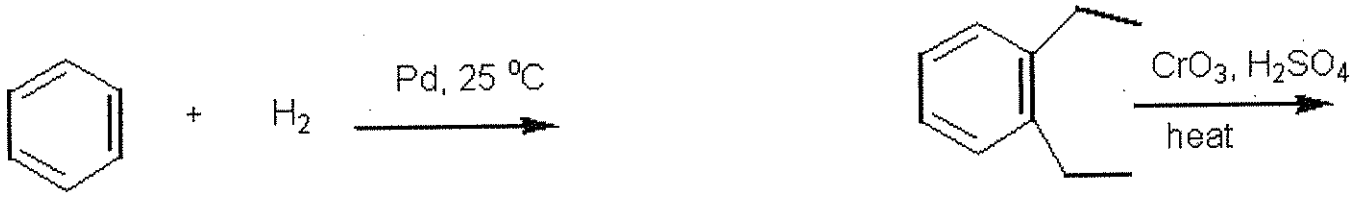

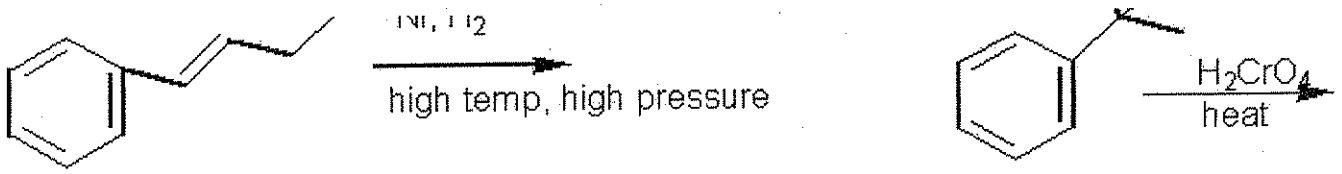

[B a c k t o S t u d y A i d s]

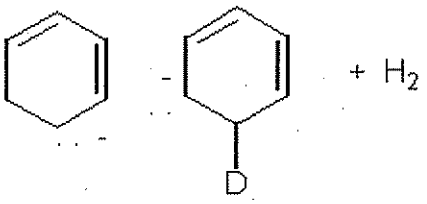

resonance forms

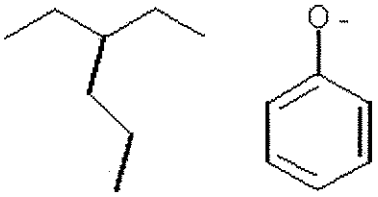

resonance forms

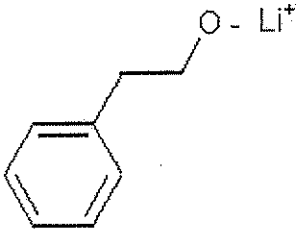

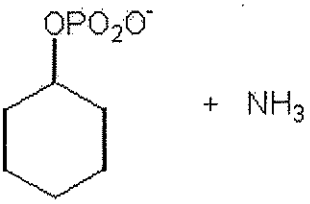

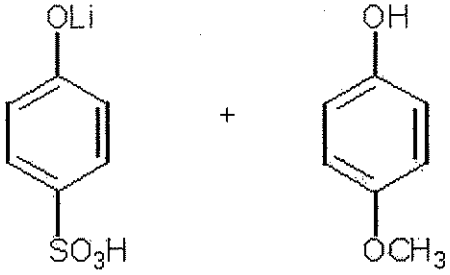

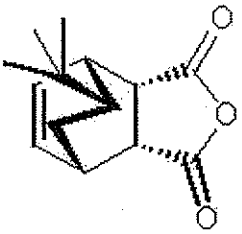

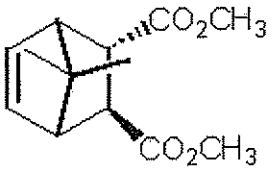

No Reaction

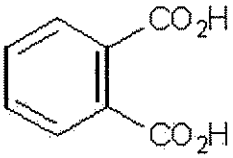

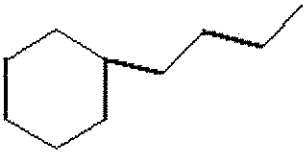

No Reaction

No Reaction

[B a c k t o S t u d y A i d s]

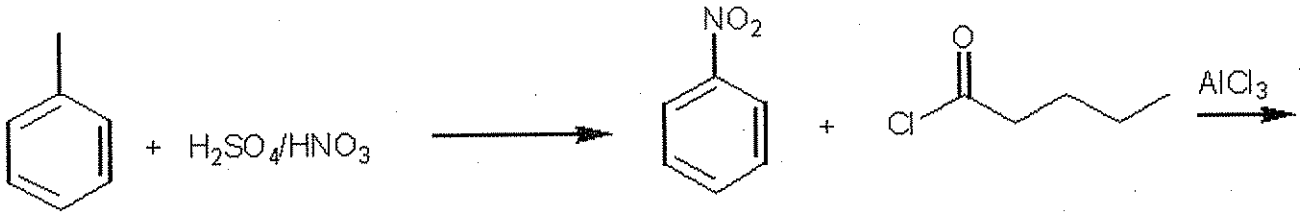

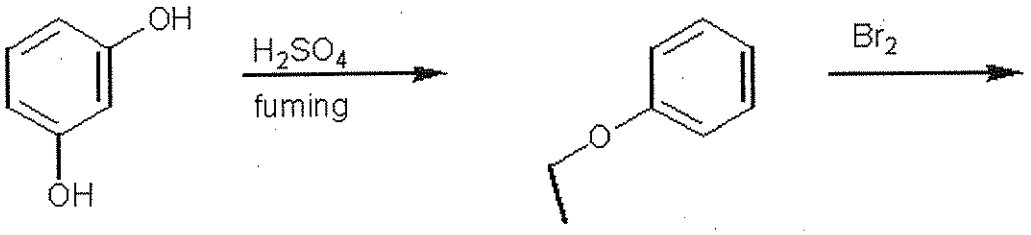

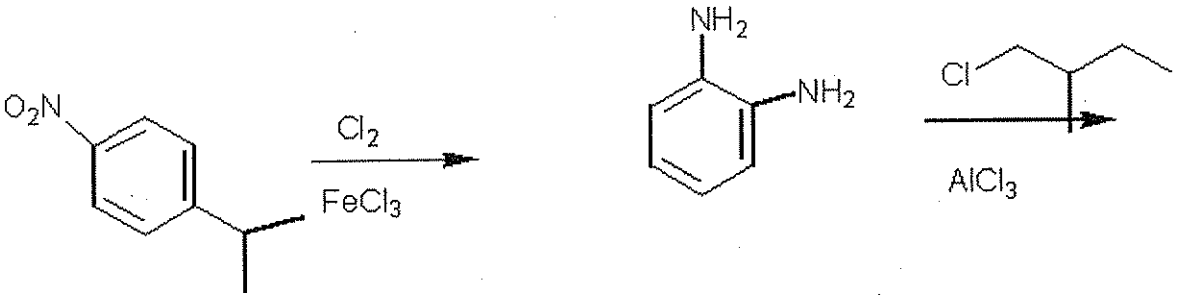

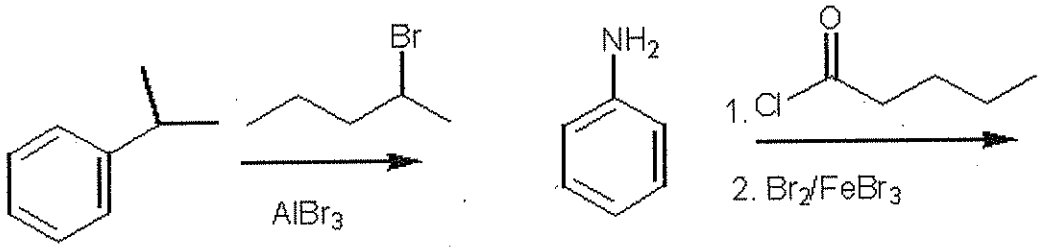

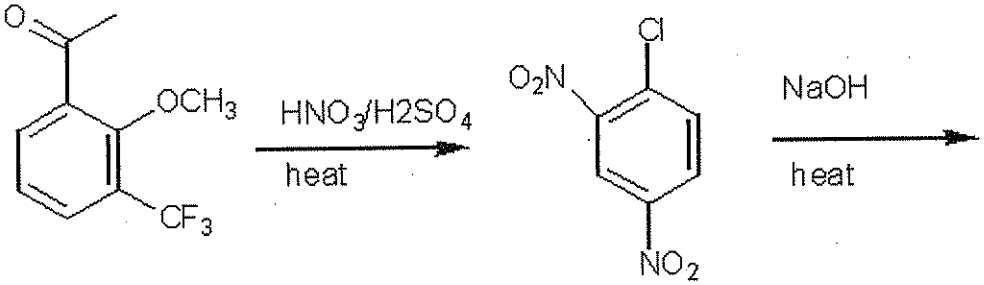

[B a c k t o S t u d y A i d s]

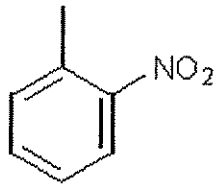

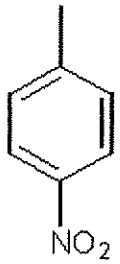

no reaction

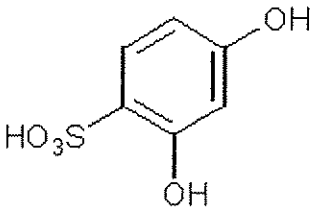

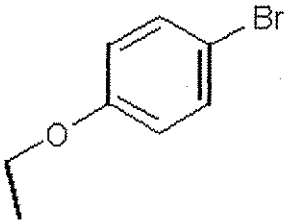

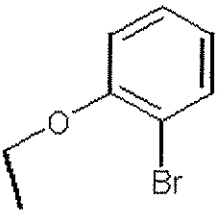

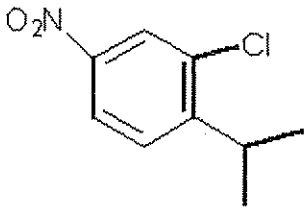

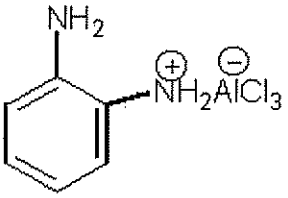

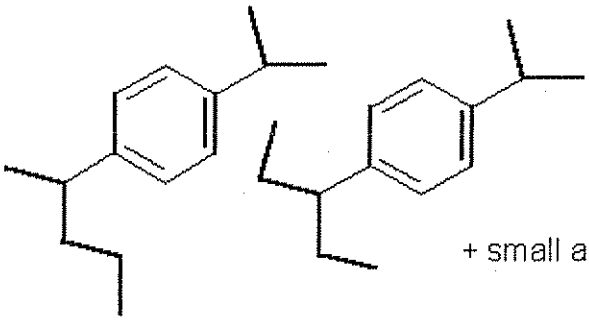

+ small amount of ortho

+ a small amount of ortho

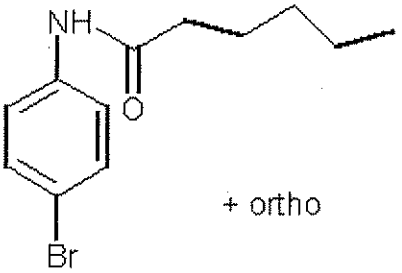

+ ortho

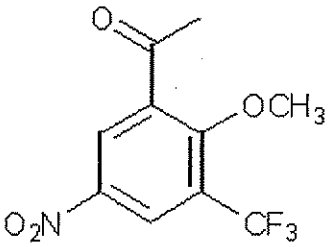

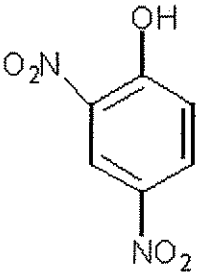

Nucleophilic Aromatic Substitution

[Back to Study Aids]